Harvest International School
British Department

Year: 1
Subject: Mathematics
Sheet 3

Name:…….... Class:……..

1) Directions: Skip count by 2's and write the missing numbers on each present.

2				10
12				20
22				30
32				40
42				50

2)Count by two's

2		6		10
12	14			20
22		26		30
32			38	40
42		46		50